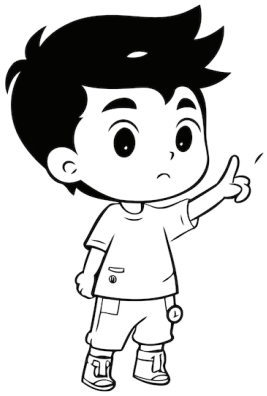

MATHEMATICS

Subtraction

Worksheet

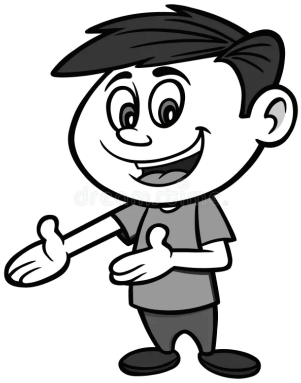

1. 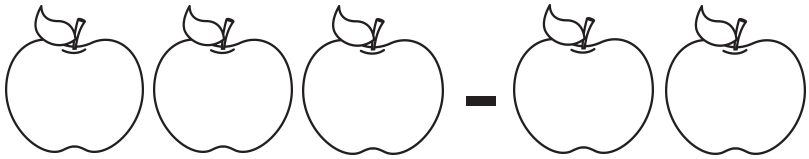 = _____

2. 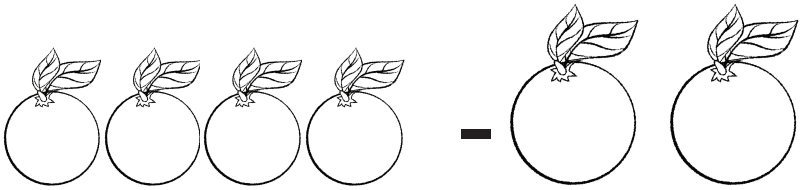 = _____

3. 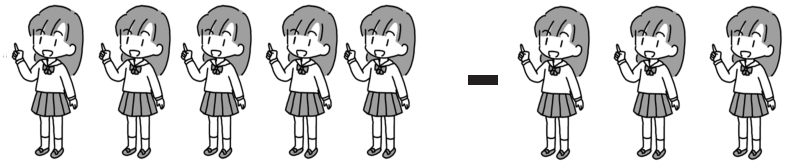 = _____

4. 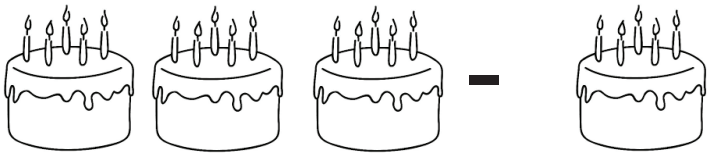 = _____

5. 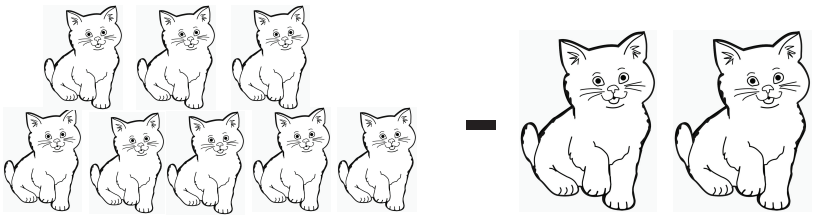 = _____