



Multiplication Arrays

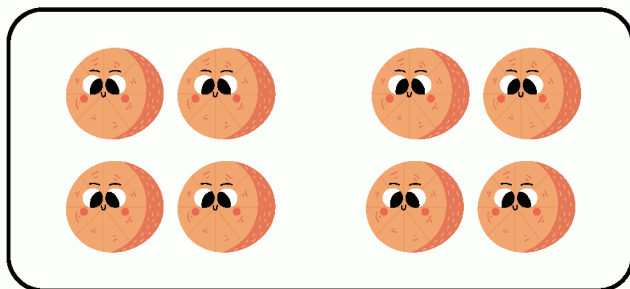
Look at the arrays and complete the multiplications




$$2 \times \square = 6$$



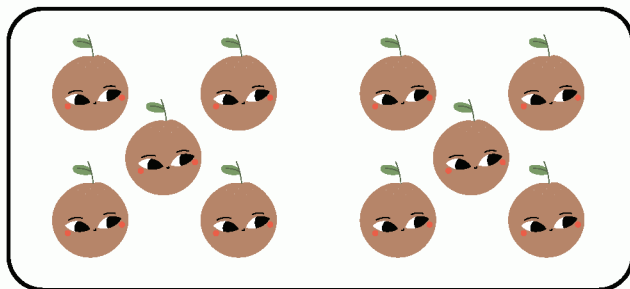
$$2 \times \square = 12$$



$$2 \times \square = 8$$



$$3 \times \square = 21$$



$$2 \times \square = 10$$