ADDITION

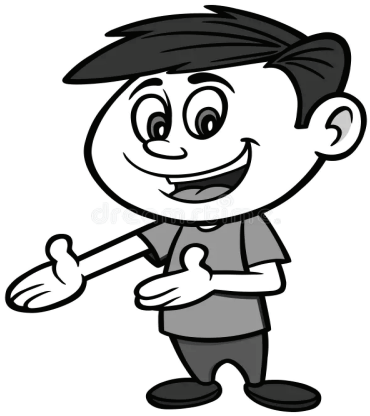

How many dots in every side of the dice?

1. 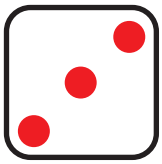 + 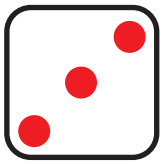 = ____

2. 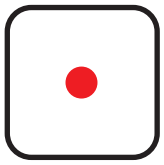 + 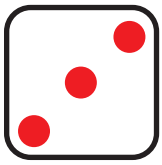 = ____

3. 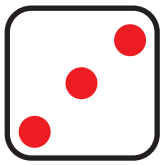 + 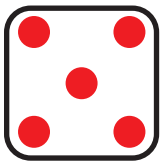 = ____

4. 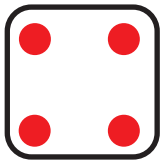 + 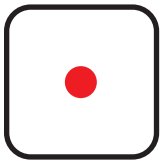 = ____

5. 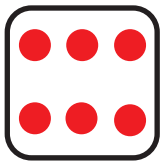 + 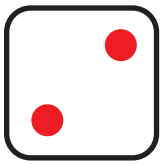 = ____