SUBTRACTING
USING PART-PART-WHOLE DIAGRAMS

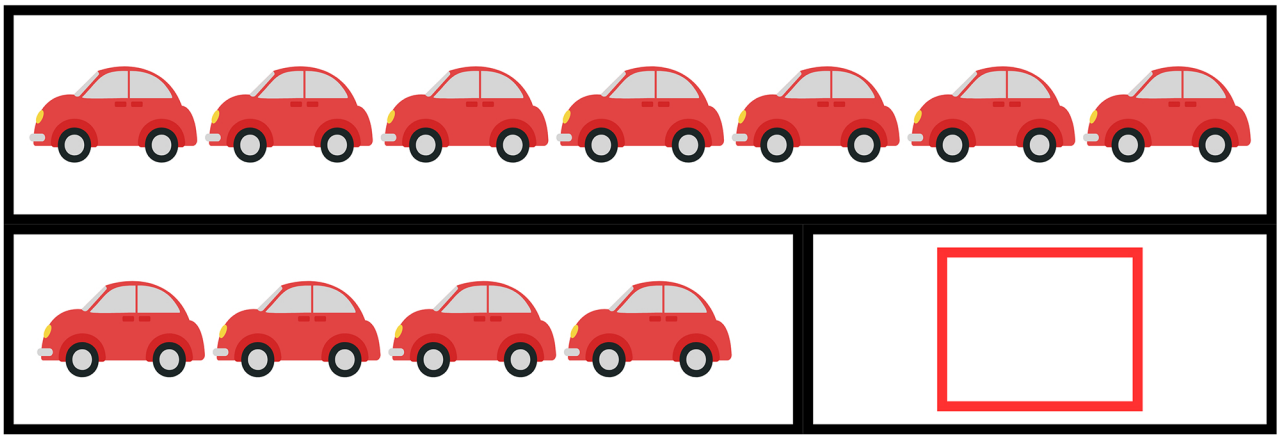

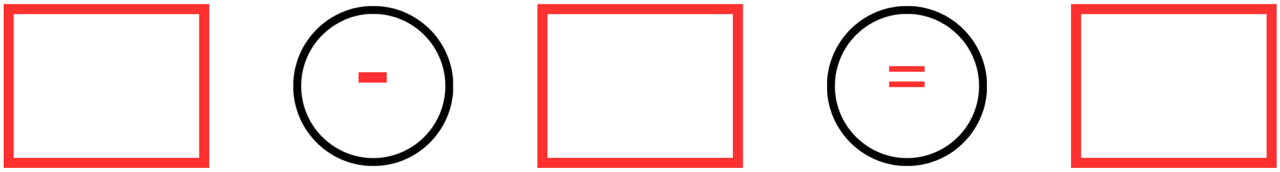

Mia was playing with 7 toy cars. 4 of them broke. How many toy cars are left with her? Write an equation and find the answer

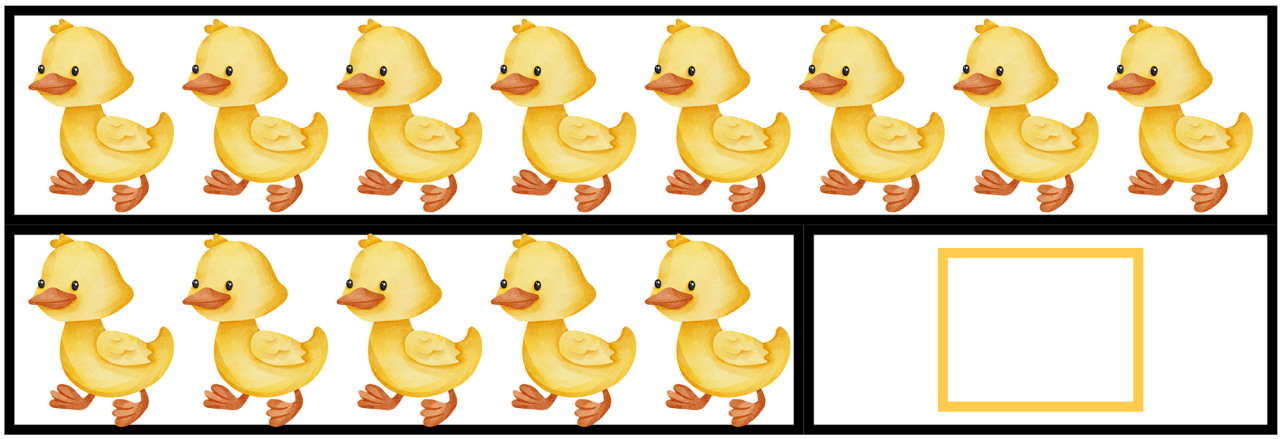

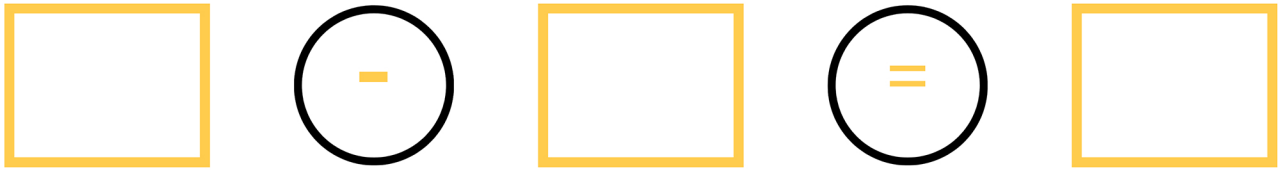

There are 8 ducks swimming in the pond. 5 came out of the pond. How many are still swimming in the pond? Write an equation and find the answer.